3D Shapes

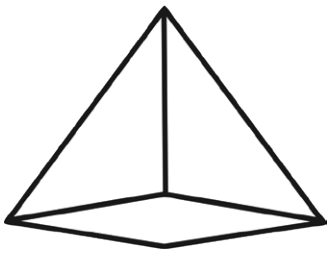

square-based pyramid

edges _____

faces/surfaces _____

vertices _____

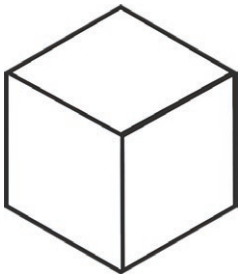

cube

edges _____

faces/surfaces _____

vertices _____

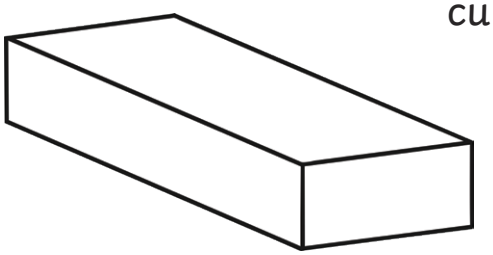

cuboid

edges _____

faces/surfaces _____

vertices _____

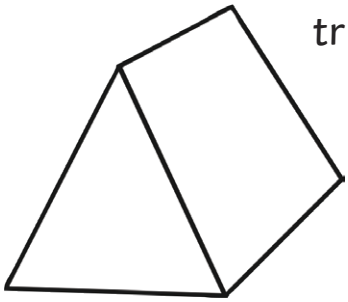

triangular prism

edges _____

faces/surfaces _____

vertices _____

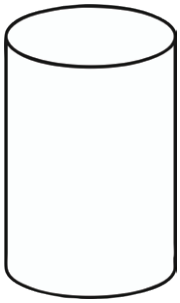

cylinder

edges _____

faces/surfaces _____

vertices _____

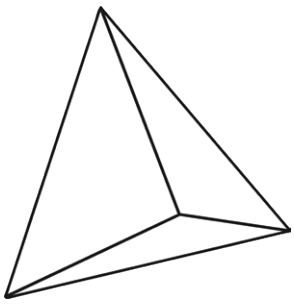

triangular-based pyramid

edges _____

faces/surfaces _____

vertices _____